# Homework 2

## Problem 1

Draw the new shapes according to the rules:

a) Change only the color. b) Change only the shape.

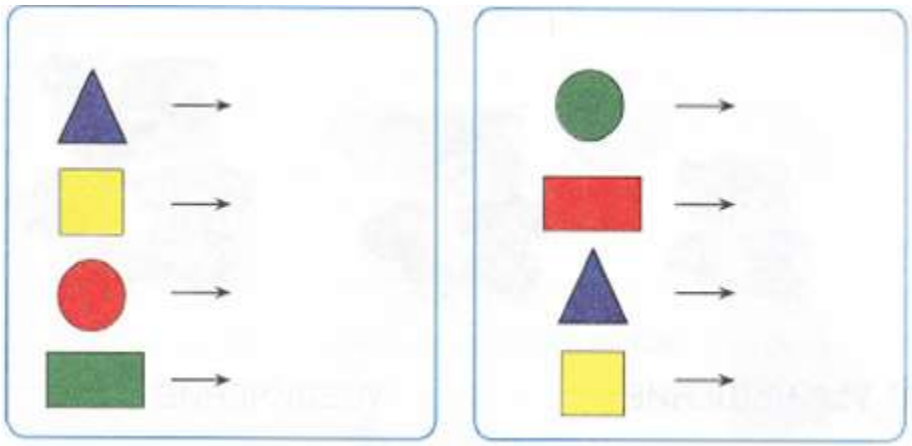

Continue the pattern.

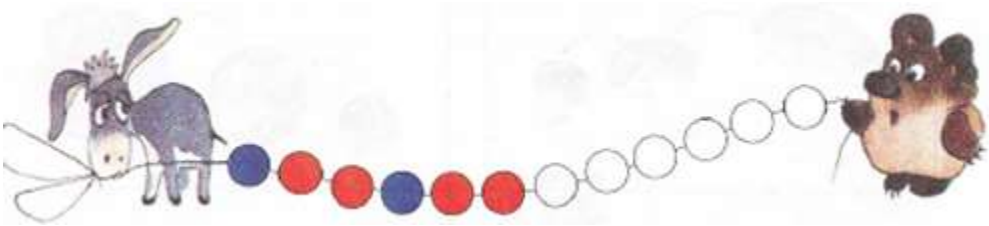

## Problem 2

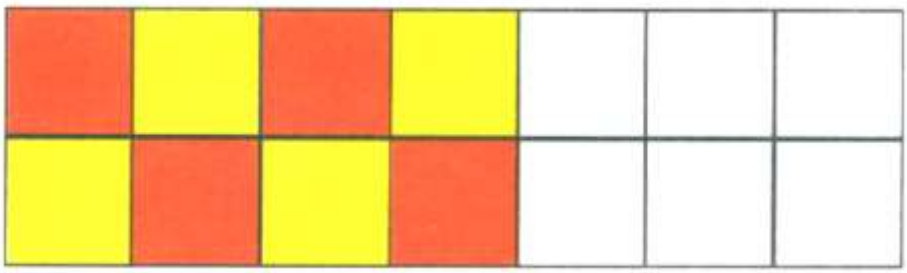

Please continue the pattern using the same colors.

## Problem 3

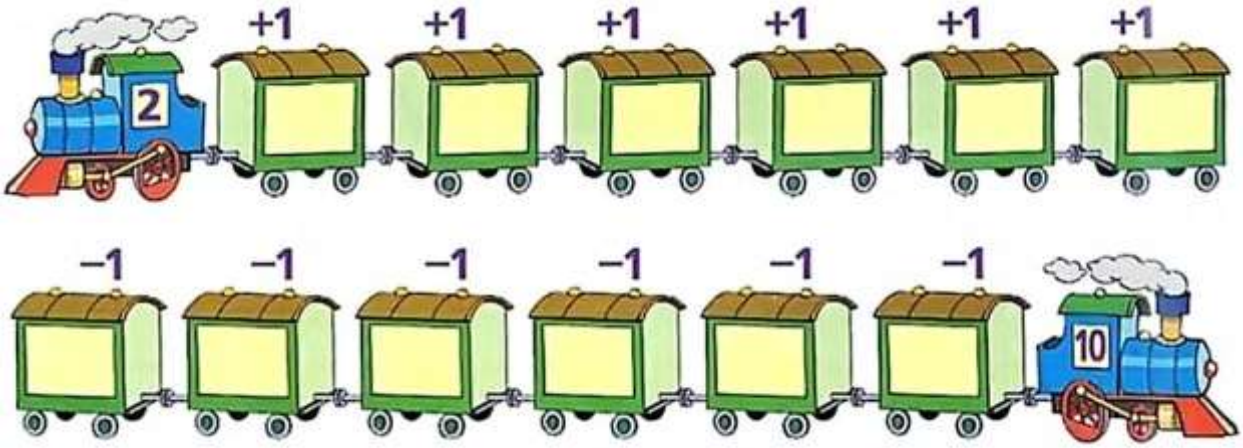

Solve the problems by adding and subtracting **1** to the number on the trains. Write your answers on the wagons.

**Problem 4**

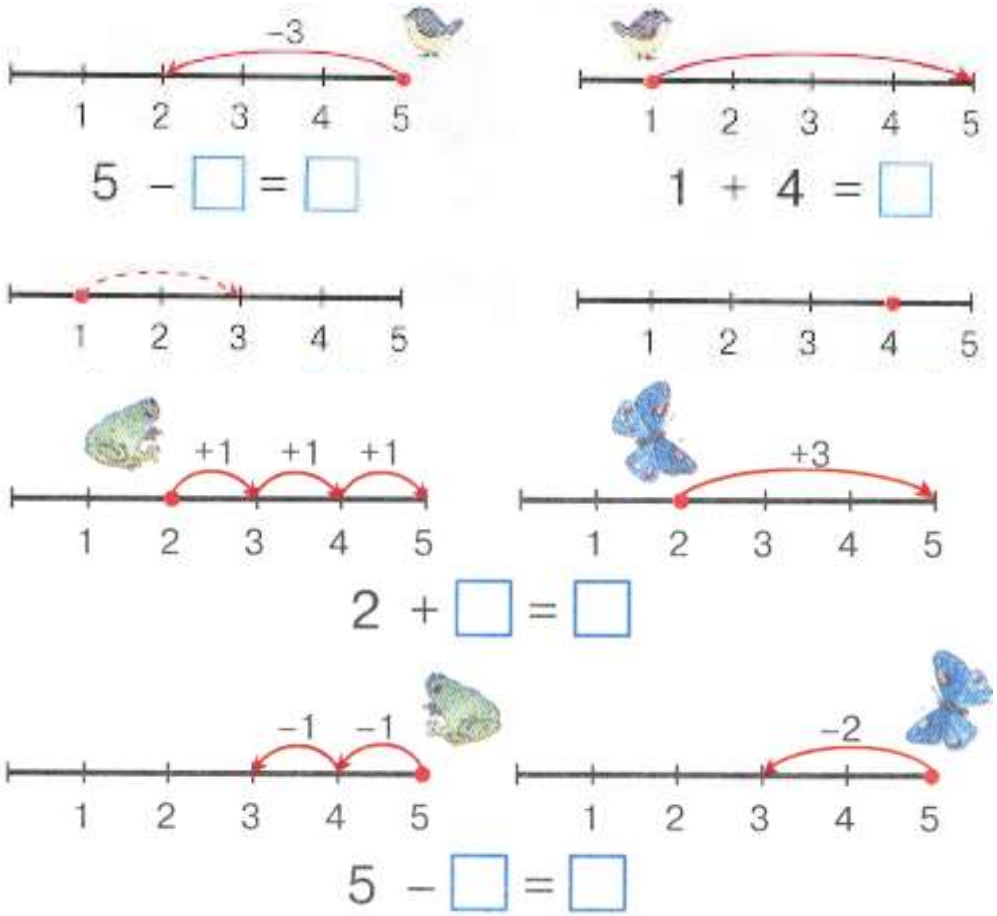

Watch each single step on the number line as you do addition and subtraction operations. Fill out the blank boxes.

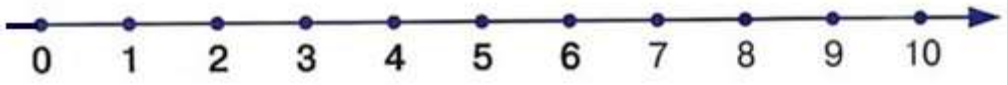

Add or subtract using the number lines.

| | | | |
|---|---|---|---|
| 2 + 2 = ☐ | 5 + 1 = ☐ | 3 − 2 = ☐ | 4 − 2 = ☐ |
| 3 + 3 = ☐ | 4 + 2 = ☐ | 2 + 3 = ☐ | 6 − 1 = ☐ |

## Problem 5

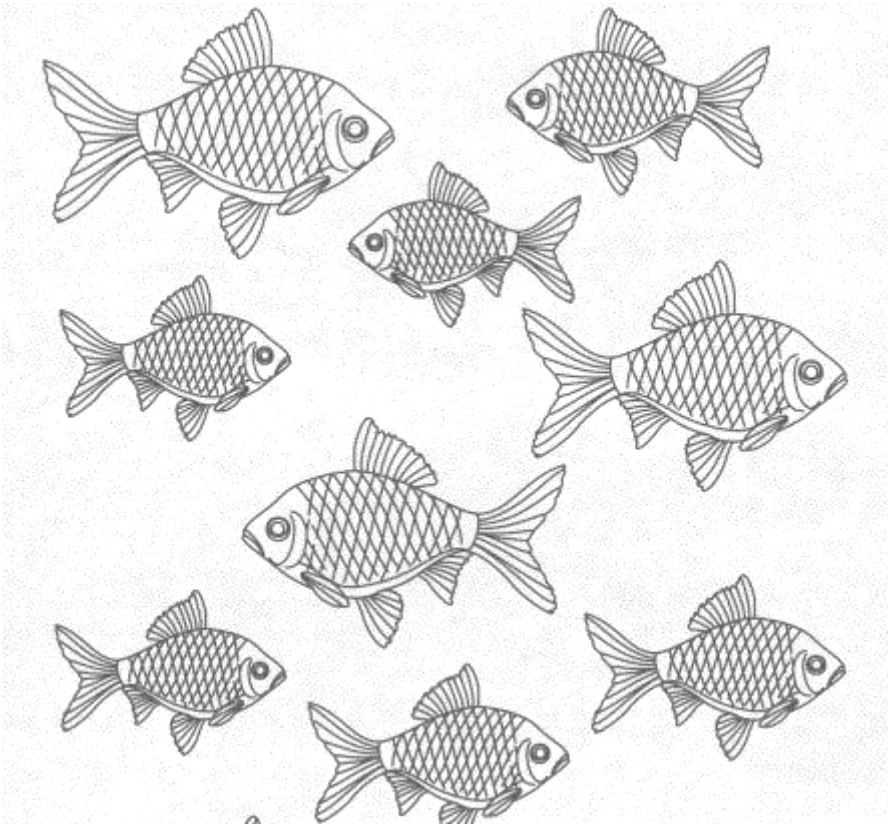

Using a yellow pencil, color in all of the fish that are swimming to the right, count them, and record that number with the same color pencil. Using a green pencil, color in the fish that are swimming to the left and record that number in green. Compare which colors of the fish there are more or less of.

**Problem 6**

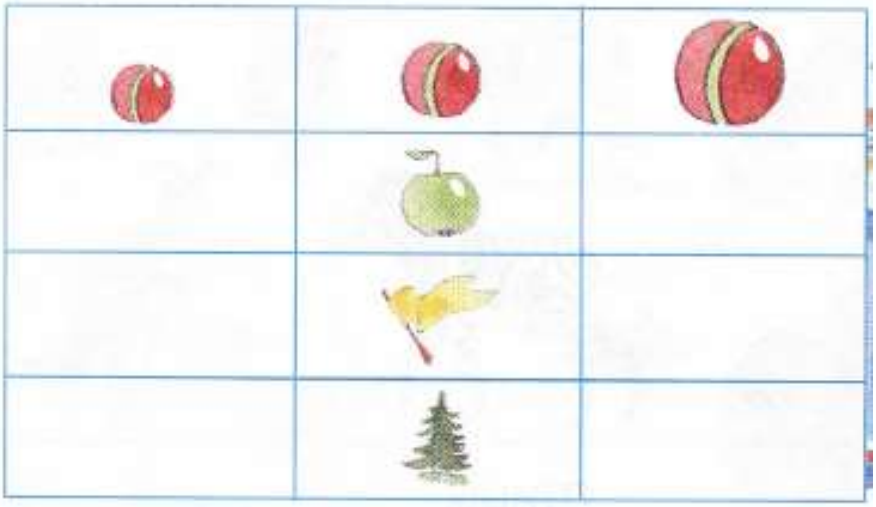

Draw the objects smaller and bigger according to the pattern.

## Problem 7

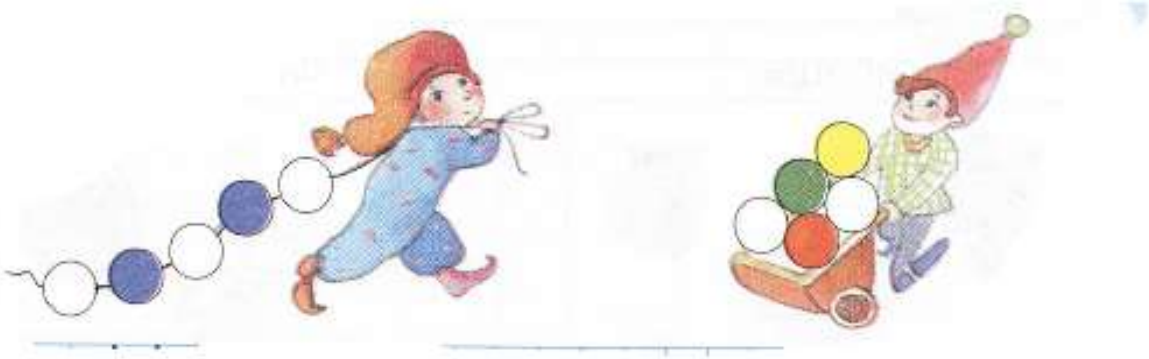

Color in the beads, but keep in mind that both boys have to have the same set of identical beads.

## Problem 8

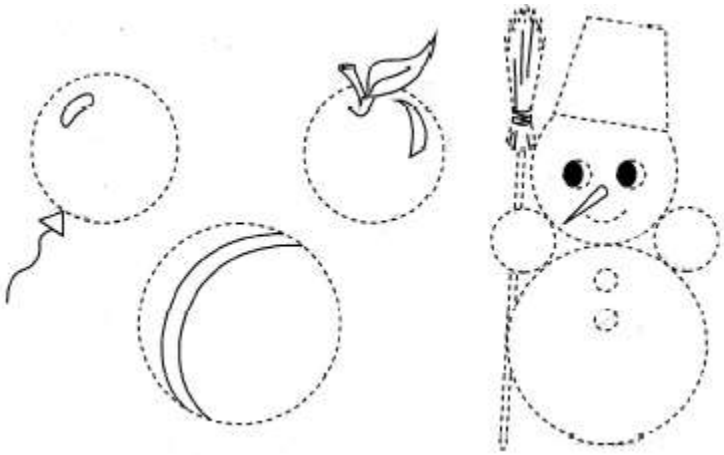

Geometry. Study Circles. Notice that circles don't have angles! Notice different sizes. Think of what resembles the shape of a circle. Trace and color all circles.